Cambridge International AS & A Level

Cambridge International Examinations
Cambridge International Advanced Subsidiary and Advanced Level

GEOGRAPHY **9696/12**

Paper 1 Core Geography **October/November 2014**

INSERT

3 hours

5533825239–I

READ THESE INSTRUCTIONS FIRST

This Insert contains all the Figures and the Photograph referred to in the questions.

This document consists of **7** printed pages and **1** blank page.

DC (SLM) 96870
© UCLES 2014

CAMBRIDGE International Examinations

https://xtremepape.rs/

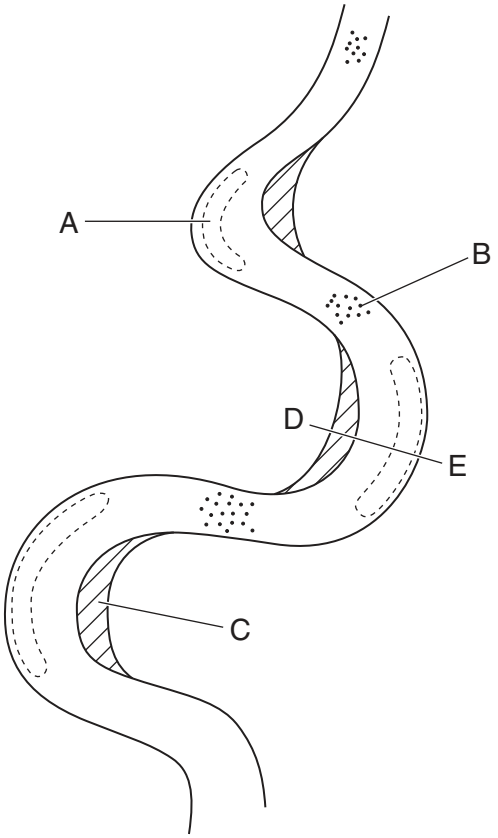

Fig. 1 for Question 1

The plan form of a river channel

© UCLES 2014

https://xtremepape.rs/

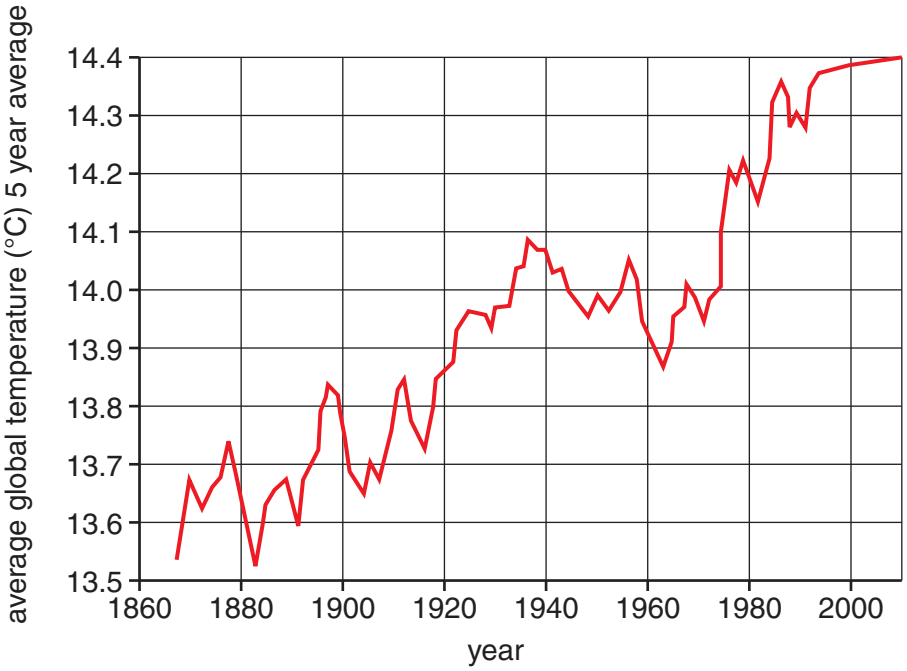

Fig. 2 for Question 2

The trend in five year average global temperature between 1860 and 2010

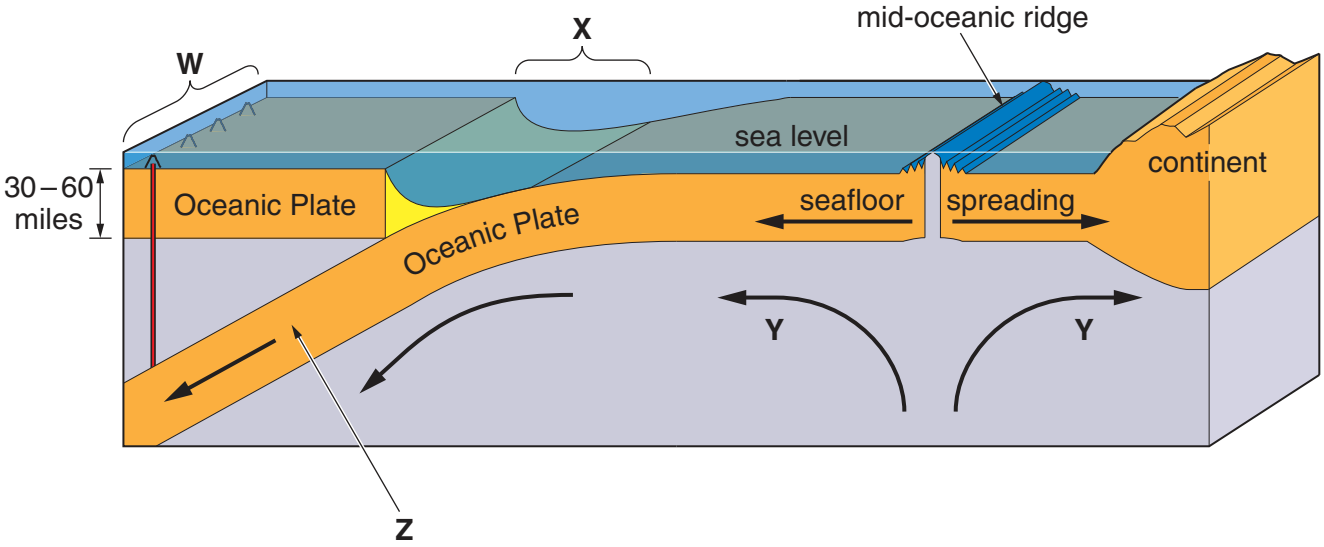

Fig. 3 for Question 3

Some features associated with plate tectonics

https://xtremepape.rs/

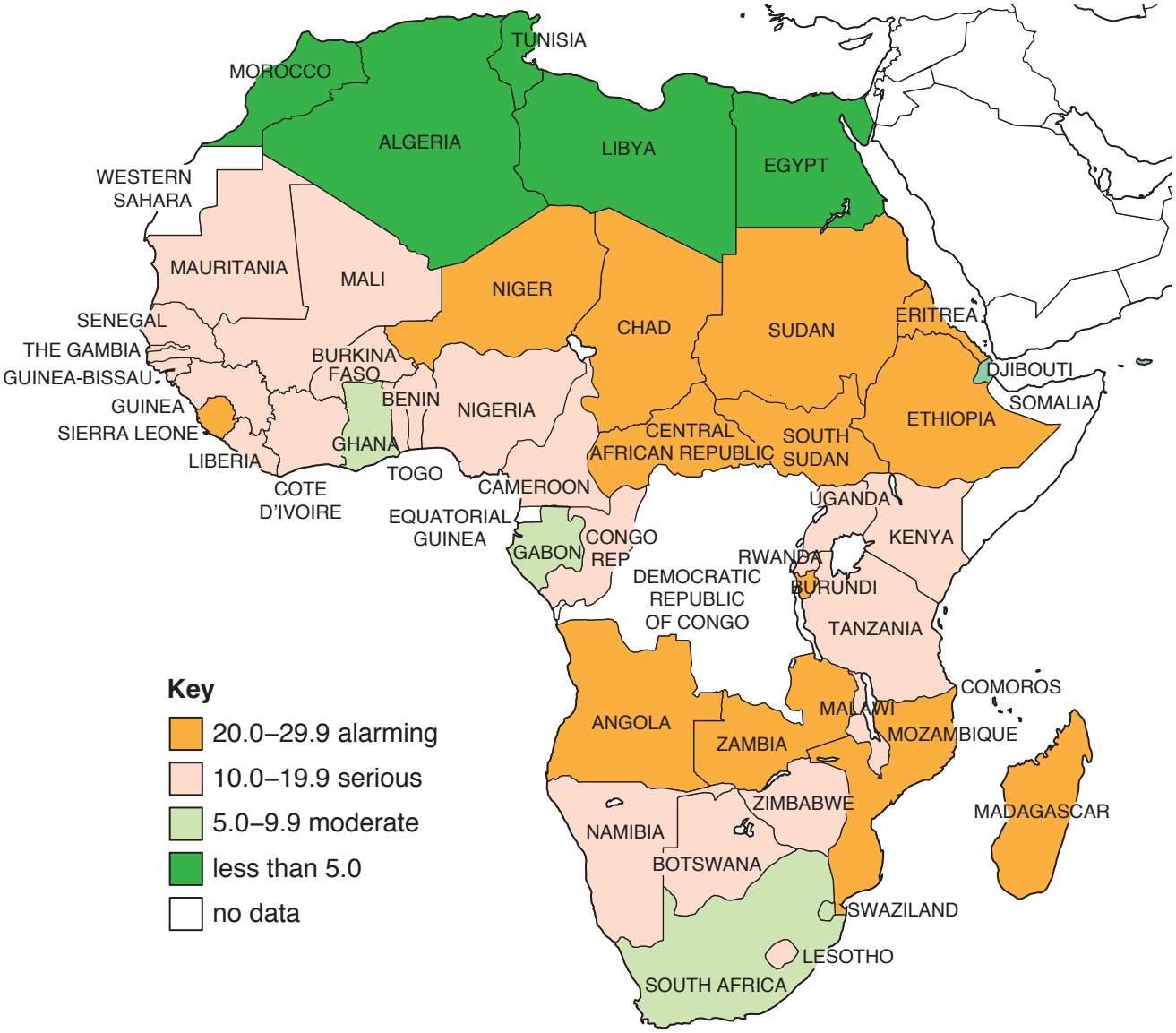

Fig. 4 for Question 4

The global hunger index (GHI) for Africa in 2012

GHI is based on the child mortality rate, the proportion of children underweight and the proportion of the population undernourished.

https://xtremepape.rs/

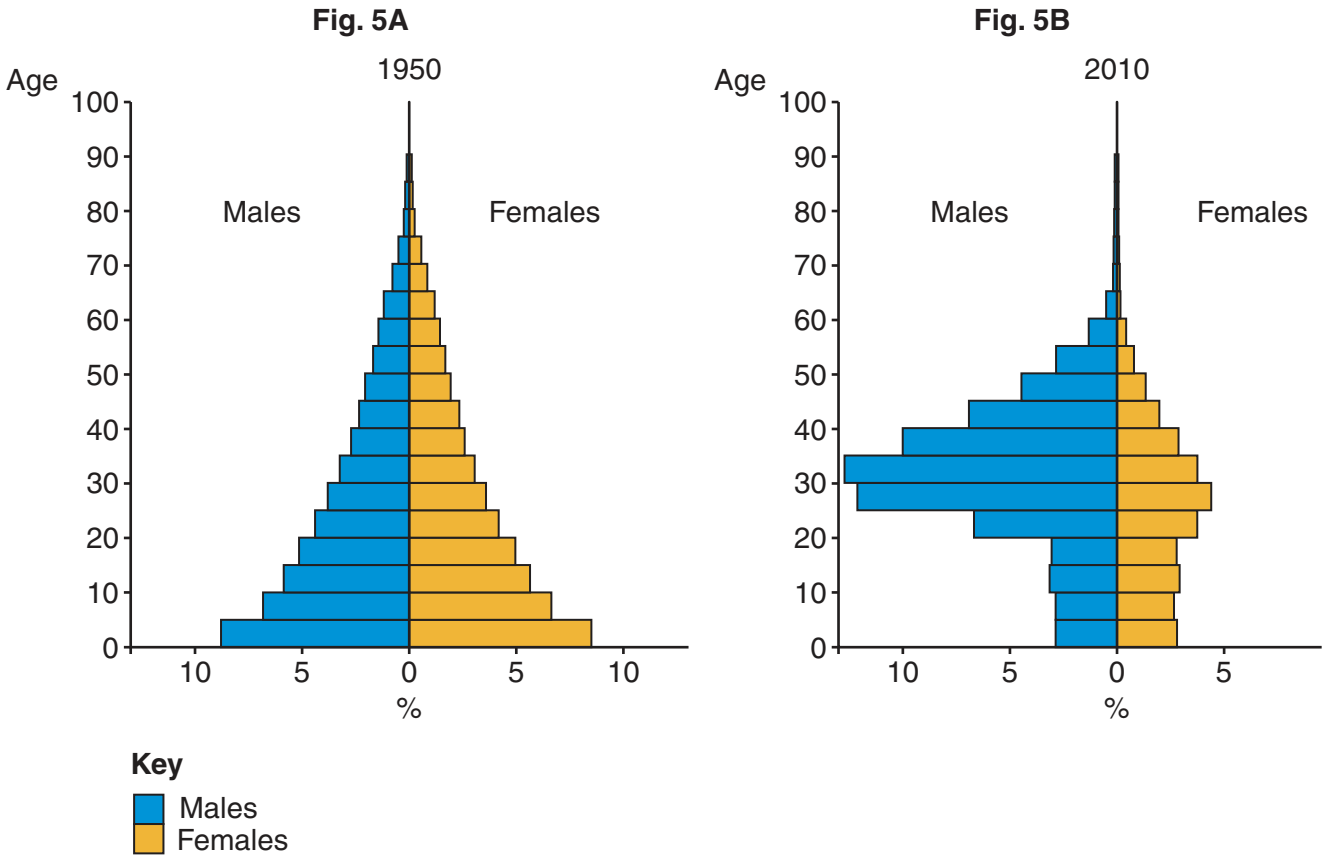

Figs 5A and 5B for Question 5

Age/sex pyramids for the United Arab Emirates in 1950 and 2010

https://xtremepape.rs/

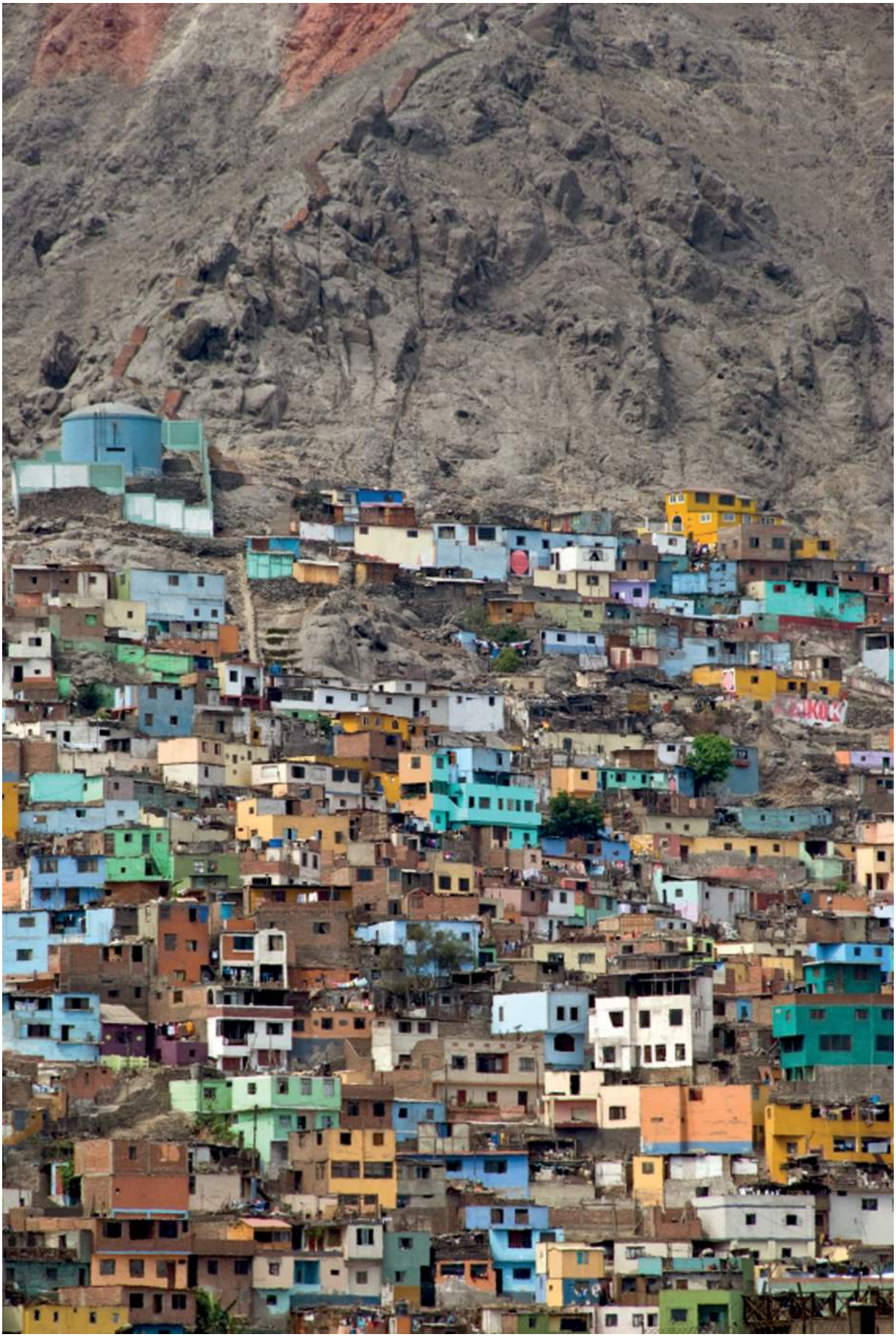

Photograph A for Question 6

A settlement at the edge of a city in an LEDC

© UCLES 2014

https://xtremepape.rs/

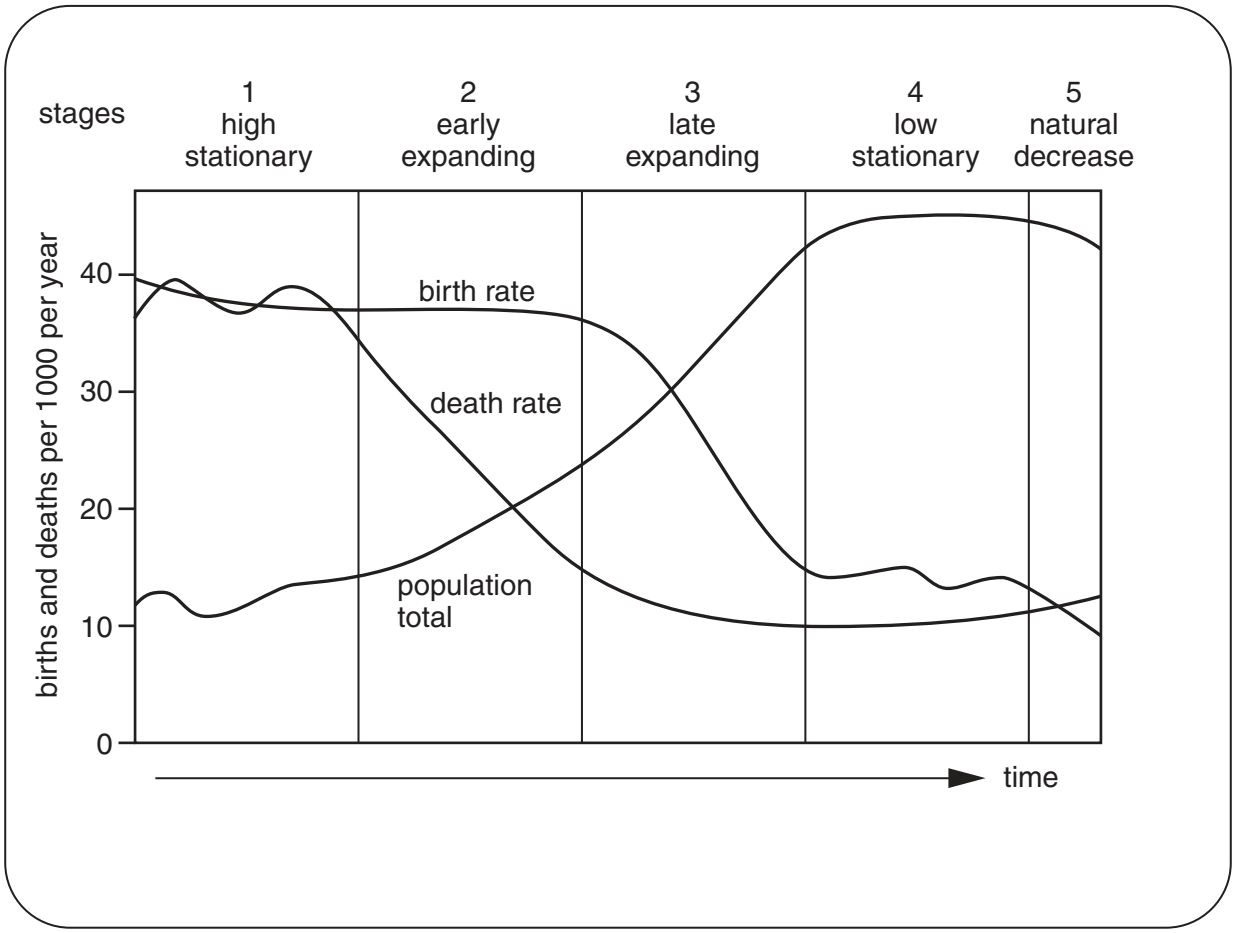

Fig. 6 for Question 10

The demographic transition model

https://xtremepape.rs/

BLANK PAGE

Copyright Acknowledgements:

Question 4 Fig. 4	© International Food Policy Research Institute; www.ifpri.org; 2012.
Question 5 Figs 5A and 5B	© United Nations Department of Economics & Social Affairs; www.un.org/esa/population/unpop.htm.
Question 6 Photograph A	© Ref: 19902090; FrankvandenBergh/iStock; *Slums*; www.iStockphoto.com.
Question 10 Fig. 6	© P Guinness & G Nagle; *IGCSE Geography*; Hodder Education; 2003.

Permission to reproduce items where third-party owned material protected by copyright is included has been sought and cleared where possible. Every reasonable effort has been made by the publisher (UCLES) to trace copyright holders, but if any items requiring clearance have unwittingly been included, the publisher will be pleased to make amends at the earliest possible opportunity.

Cambridge International Examinations is part of the Cambridge Assessment Group. Cambridge Assessment is the brand name of University of Cambridge Local Examinations Syndicate (UCLES), which is itself a department of the University of Cambridge.

© UCLES 2014

https://xtremepape.rs/